さんすう

がつ　にち　なまえ

(1) つぎの　けいさんを　しましょう。

やりかた

8 ＋ 6 ＝ 14

たして10にする

2ののこりのすうじ

2　4

式(1)
8＋2＝10

式(2)
6－2＝4

式(3) 10＋4＝14

❶ 7 ＋ 3 ＝ □

❷ 7 ＋ 7 ＝ □

❸ 9 ＋ 2 ＝ □

❹ 9 ＋ 9 ＝ □

❺ 5 ＋ 9 ＝ □

❻ 6 ＋ 9 ＝ □