算数（さんすう）

がつ　にち　なまえ

あわせて　いくつでしょう。

❶ 3 + 1 = □

❷ 2 + 3 = □

❸ 1 + 4 = □

❹ 4 + 2 = □

❺ 3 + 4 = □

❻ 2 + 2 = □

❼ 4 + 4 = □

❽ 6 + 1 = □

❾ 5 + 2 = □

❿ 3 + 6 = □